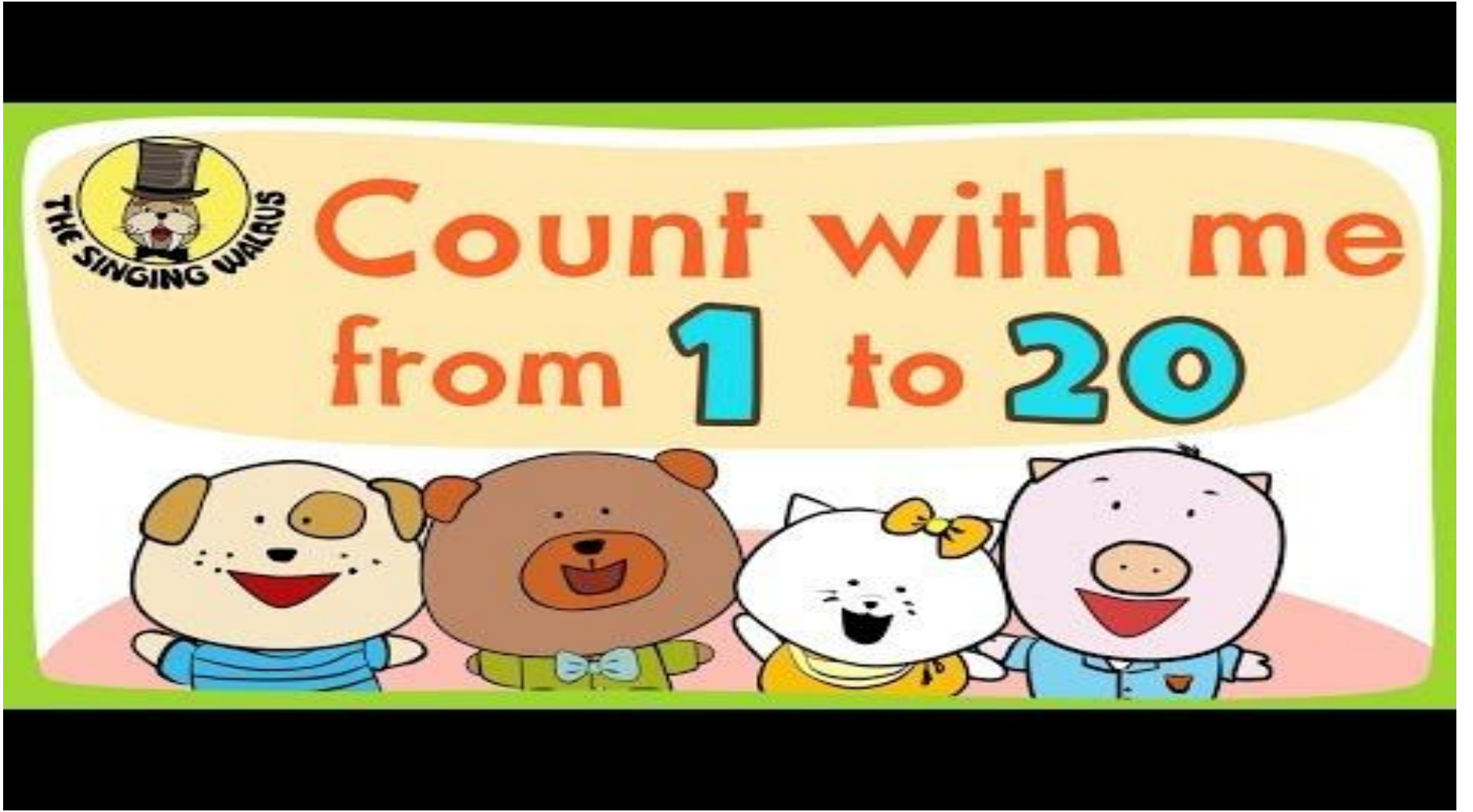
THE SINGING WALRUS

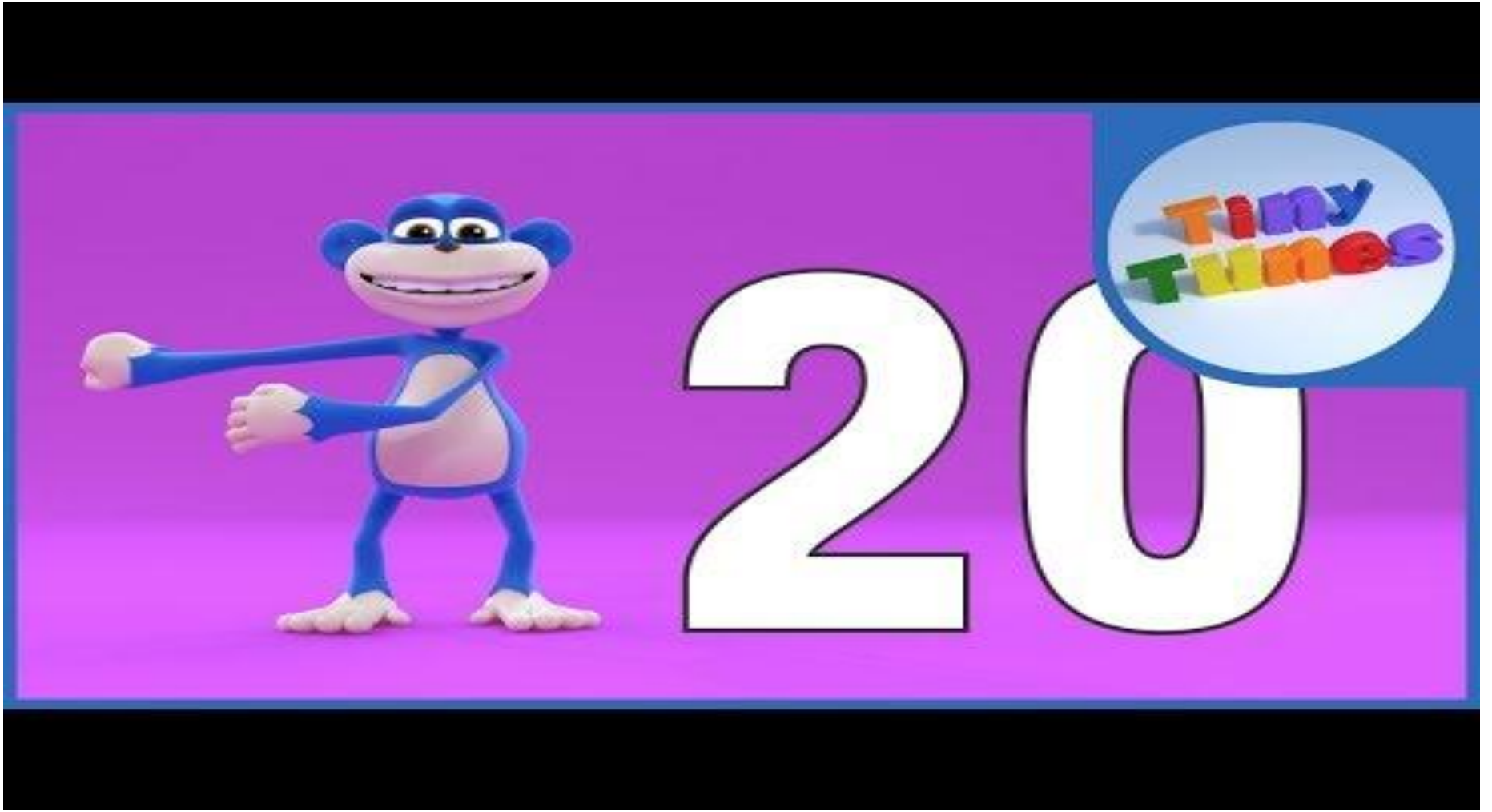

Count with me
from 1 to 20

Tiny Times
20

Count by 2s

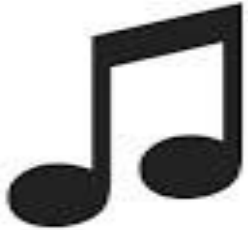

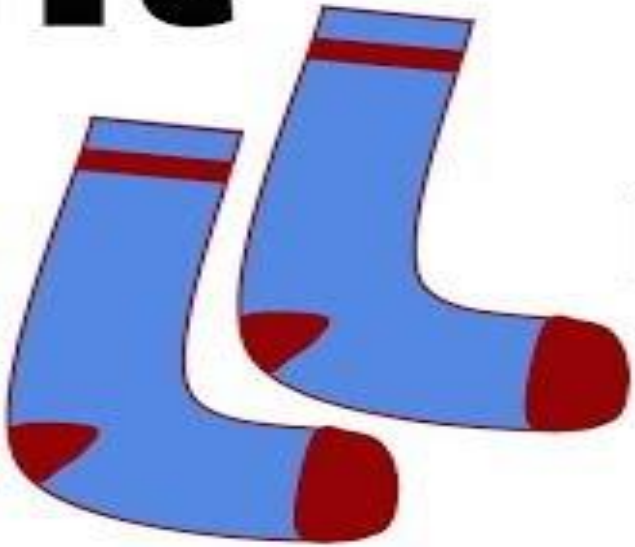

Look at these numbers. Pick a number and collect that many objects from around your home. Count carefully!

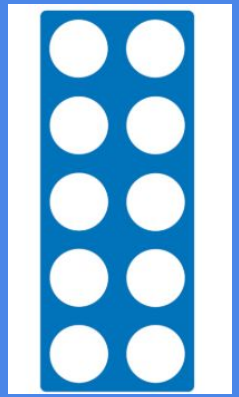

10

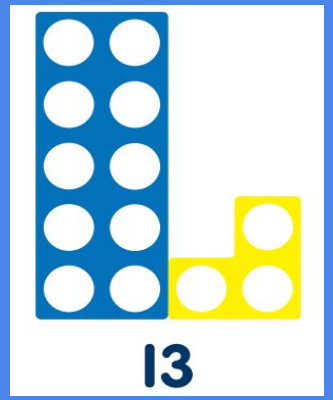

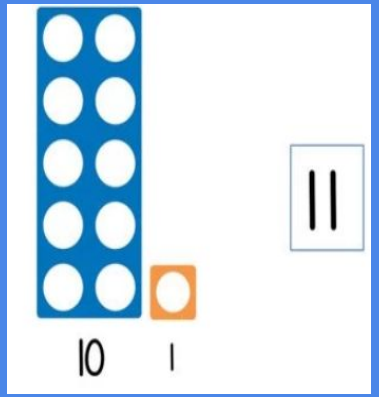

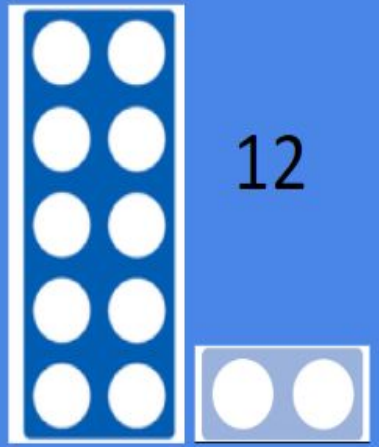

12

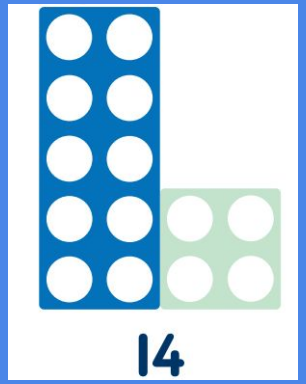

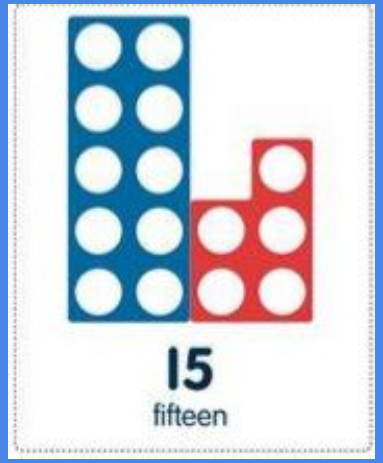

Find the numbers- 10,11,12,13,14 and 15 on the numberline. Can you do that many jumps, claps, hops etc?

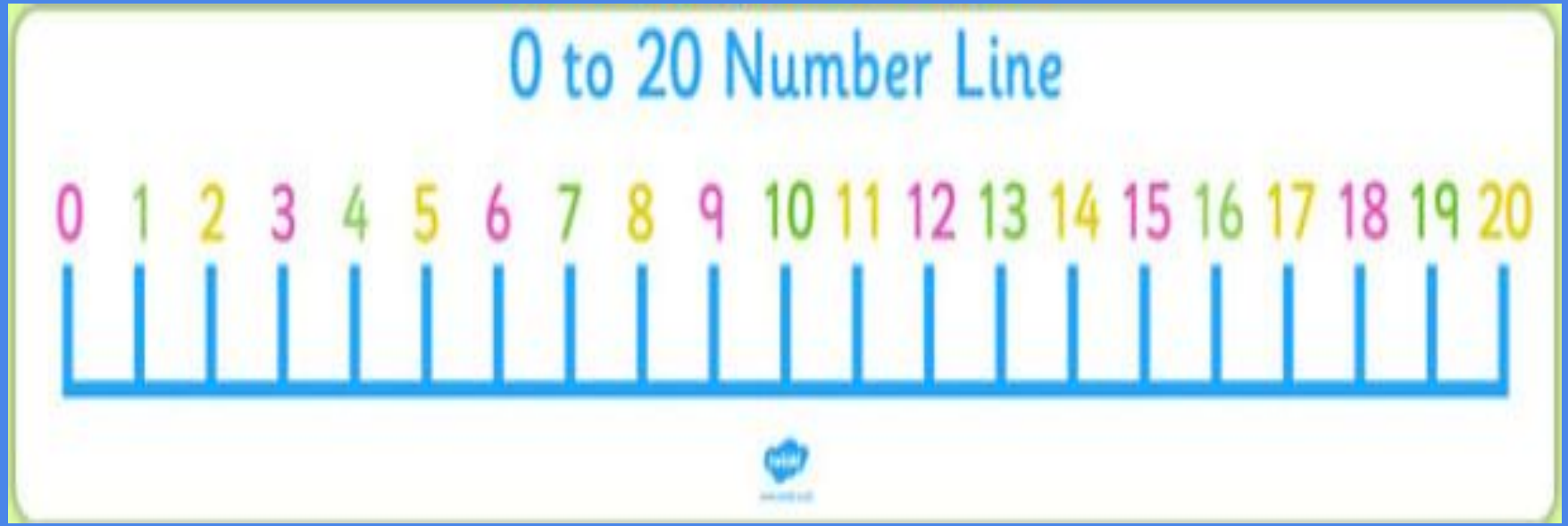

Pick a number. What is one more? One less?

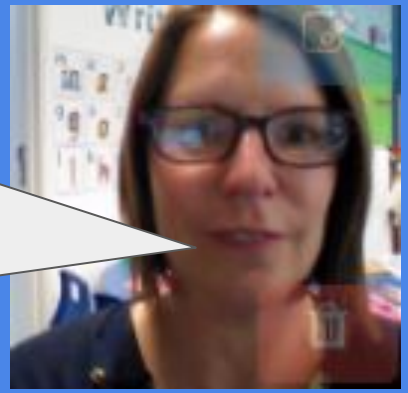

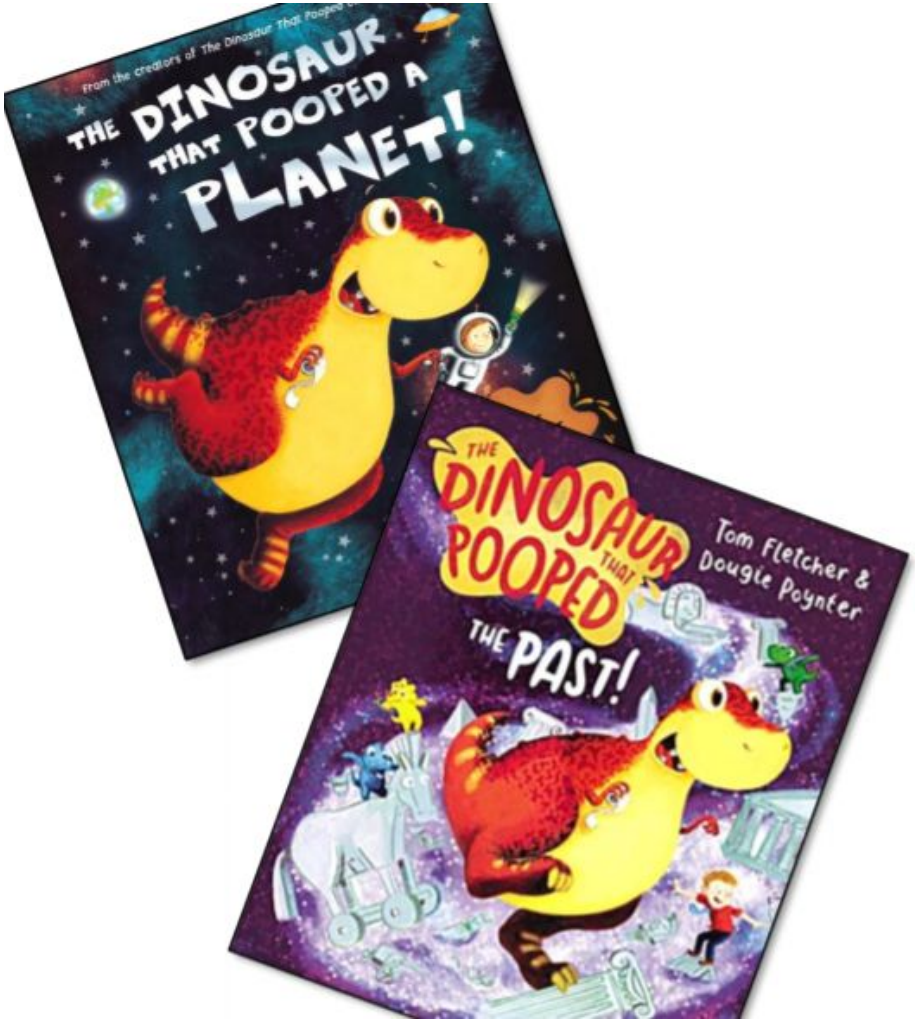

Can you work out how many the dinosaur has pooped?! Show me how many…. Email your maths learning to wattsc@st-josephs.plymouth.sch.uk

Pooping Planets

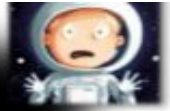

That Dinosaur just keeps on pooping! Keep an eye on him! Can you tell us how many that would be?

Talking Together

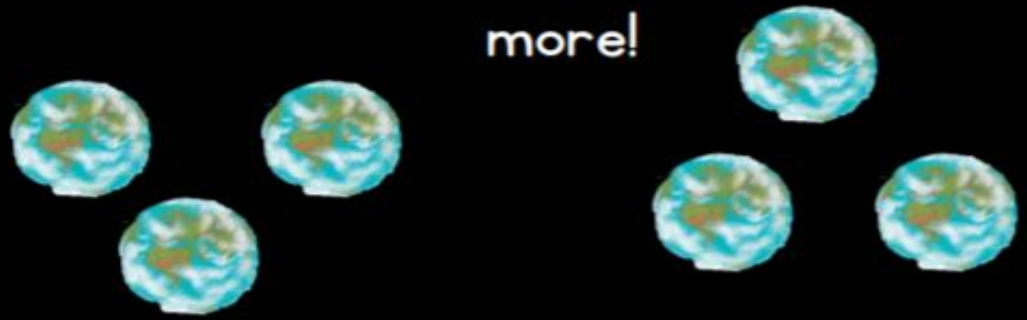

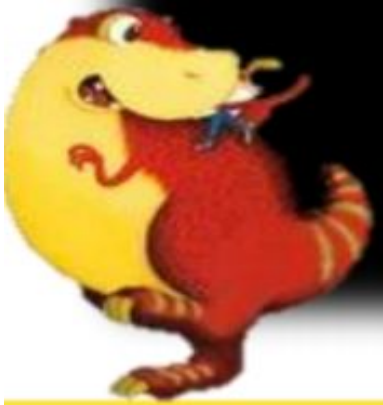

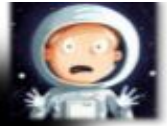

Danny is worried. The Dinosaur's tummy is rumbling. He is pooping planets! Count the planets the Dinosaur has pooped out and tell us how many there will be if he poops one more!

Talking Together

Danny is worried. The Dinosaur's tummy is rumbling. He is pooping planets! Count the planets the Dinosaur has pooped out and tell us how many there will be if he poops one more!

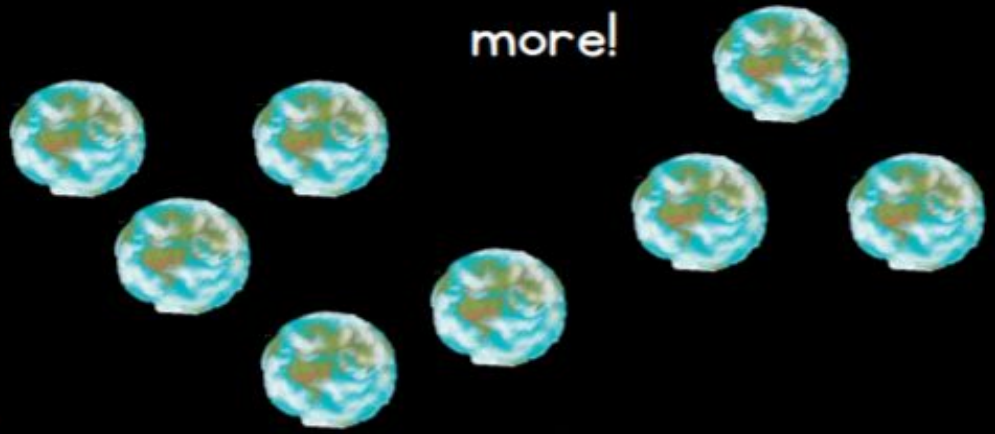

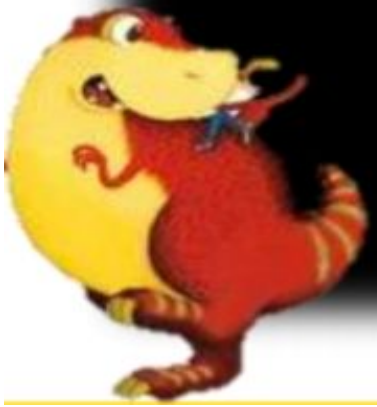

White Rose Maths

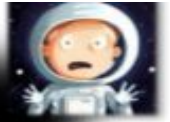

Talking Together

Danny is worried. The Dinosaur's tummy is rumbling. He is pooping planets! Count the planets the Dinosaur has pooped out and tell us how many there will be if he poops one more!

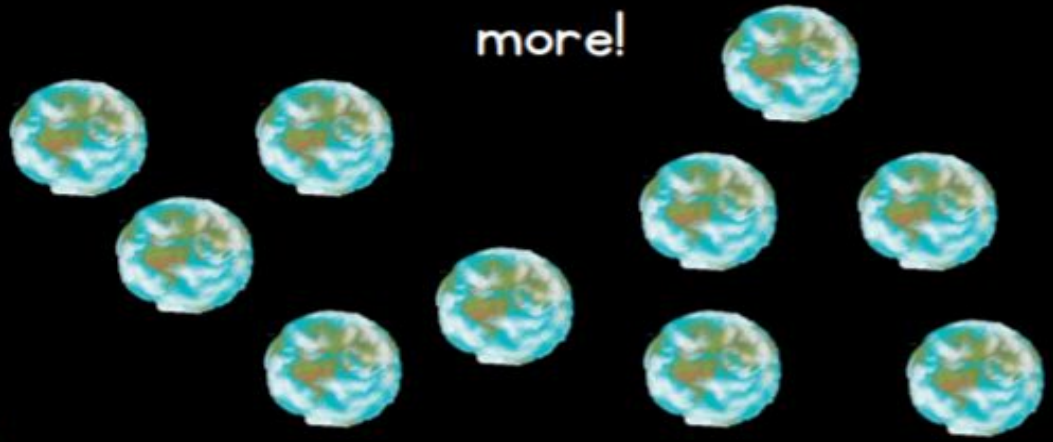

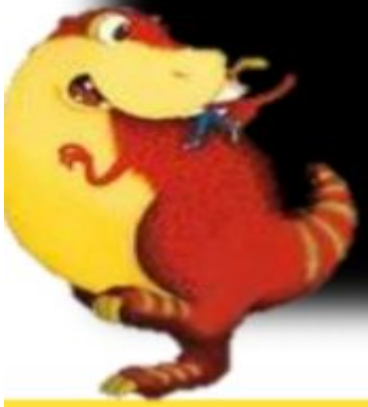

White Rose Maths

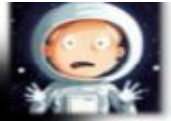

Talking Together

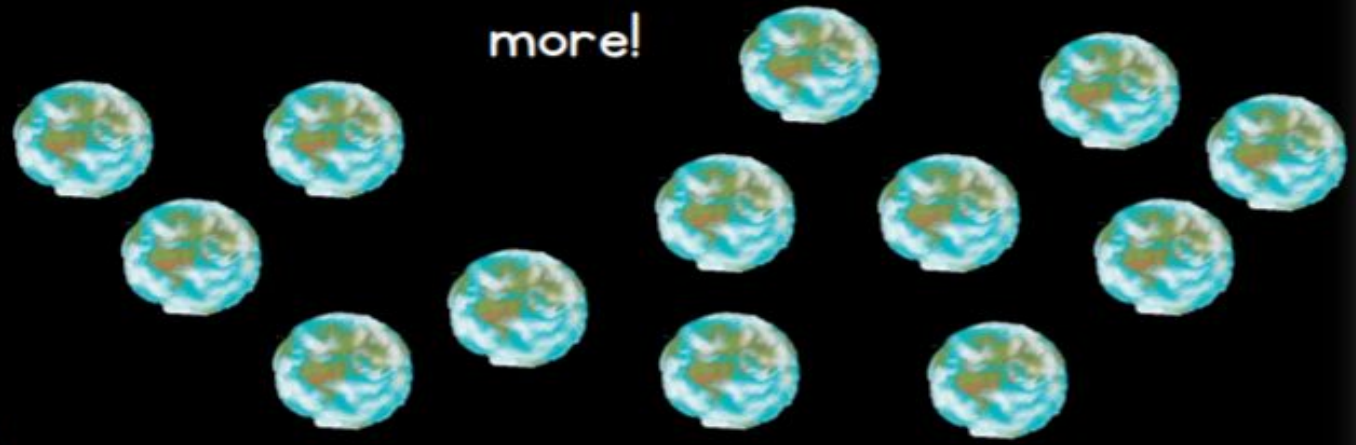

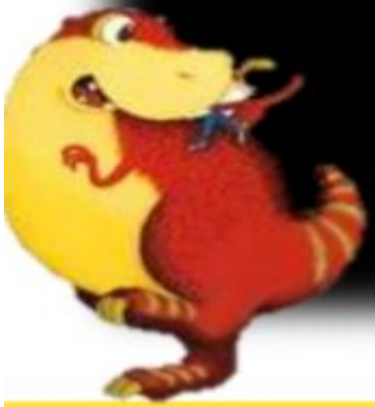

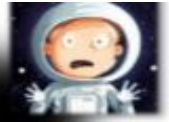

Danny is worried. The Dinosaur's tummy is rumbling. He is pooping planets! Count the planets the Dinosaur has pooped out and tell us how many there will be if he poops one more!

Talking Together

Danny is worried. The Dinosaur's tummy is rumbling. He is pooping planets! Count the planets the Dinosaur has pooped out and tell us how many there will be if he poops one more!

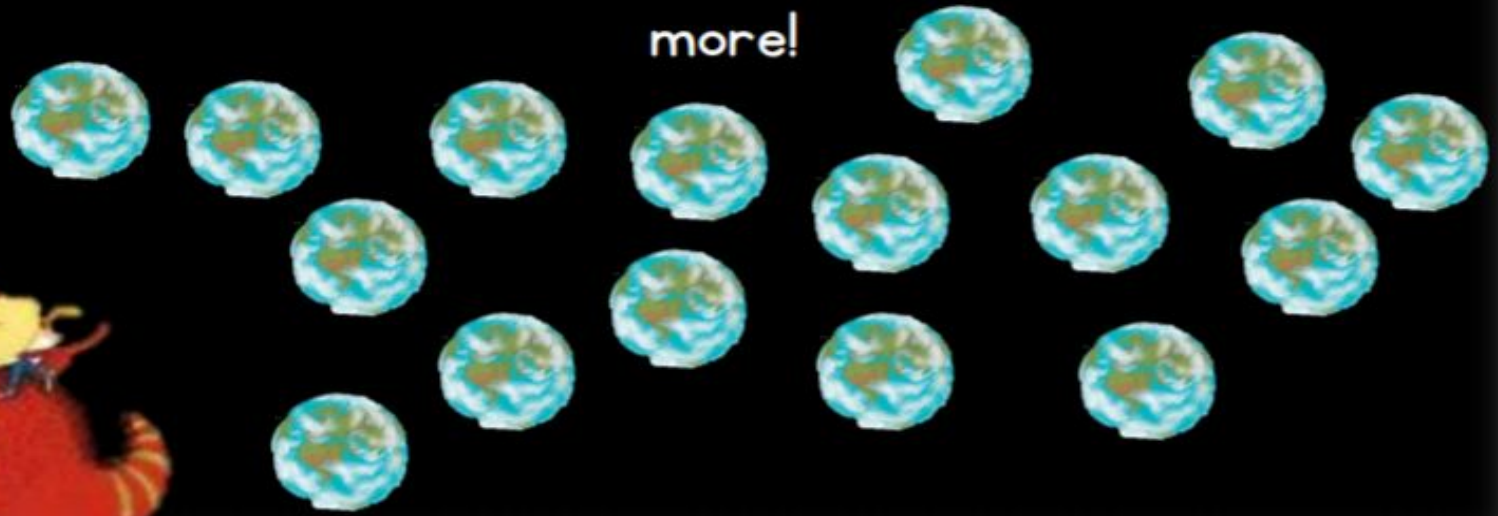

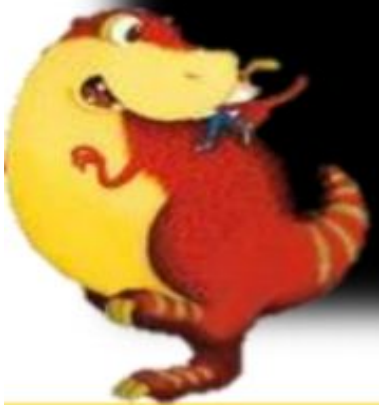

White Rose Maths

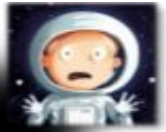

Talking Together

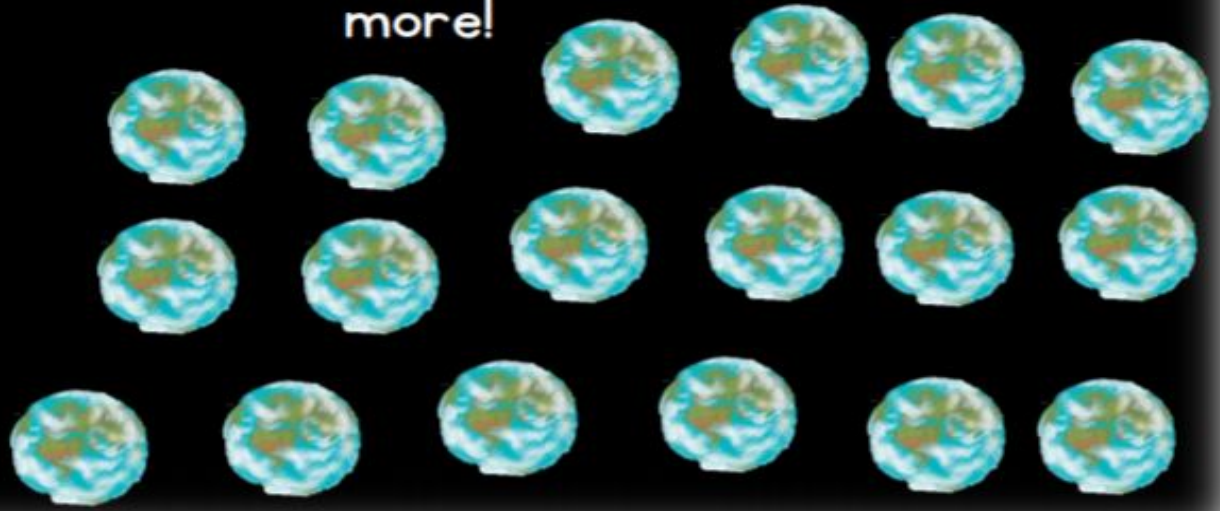

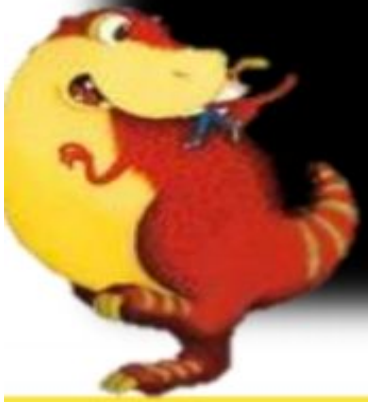

Danny is worried. The Dinosaur's tummy is rumbling. He is pooping planets! Count the planets the Dinosaur has pooped out and tell us how many there will be if he poops one more!

White Rose Maths